Laboratório de Matemática

Ficha: A5T2S8F02.123

Tema: Sólidos Geométricos
Subtema: Planificação de Sólidos

Identificação:

_____

1. Observa as planificações e escreve o nome do sólido que ela representa:

	Planificação	Nome do Sólido		Planificação	Nome do Sólido
a.	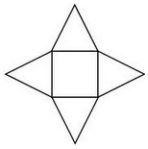		b.	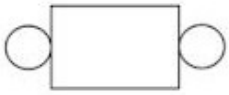	
c.	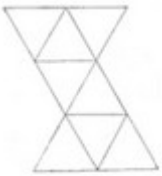		d.	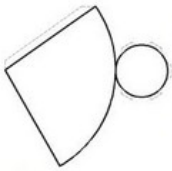	
e.	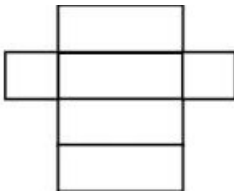		f.	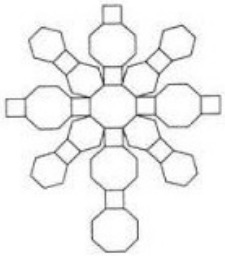	
g.	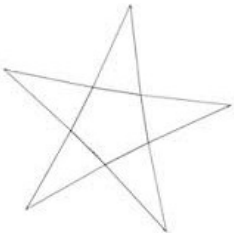		h.	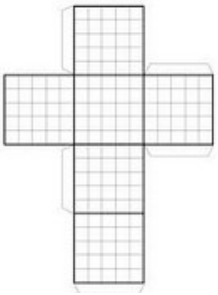	

Laboratório de Matemática

Ficha: A5T2S8F02.123

Tema: Sólidos Geométricos
Subtema: Planificação de Sólidos

Identificação:

_____

i.	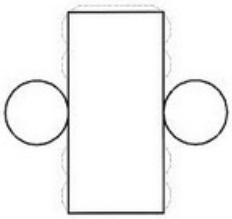		j.	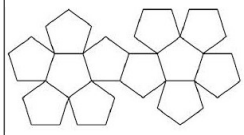	
k.	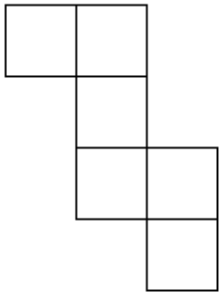		l.	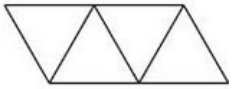	
m.	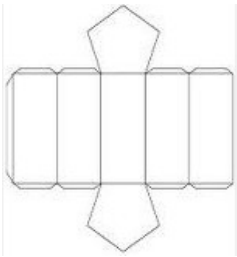		n.	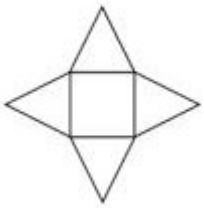	
o.	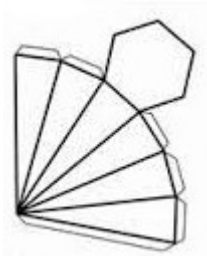		p.	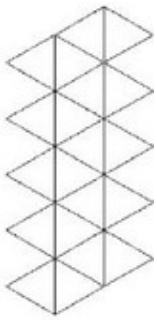	

Ficha: A5T2S8F02.123

Tema: Sólidos Geométricos
Subtema: Planificação de Sólidos

Identificação:

_____

2. Quem sou?

a. A minha planificação tem 4 faces triangulares e 1 face quadrangular.

b. A minha planificação tem 6 faces retangulares.

c. A minha planificação tem 2 faces hexagonais e 6 faces quadrangulares.

d. A minha planificação tem 1 retângulo e dois círculos

3.

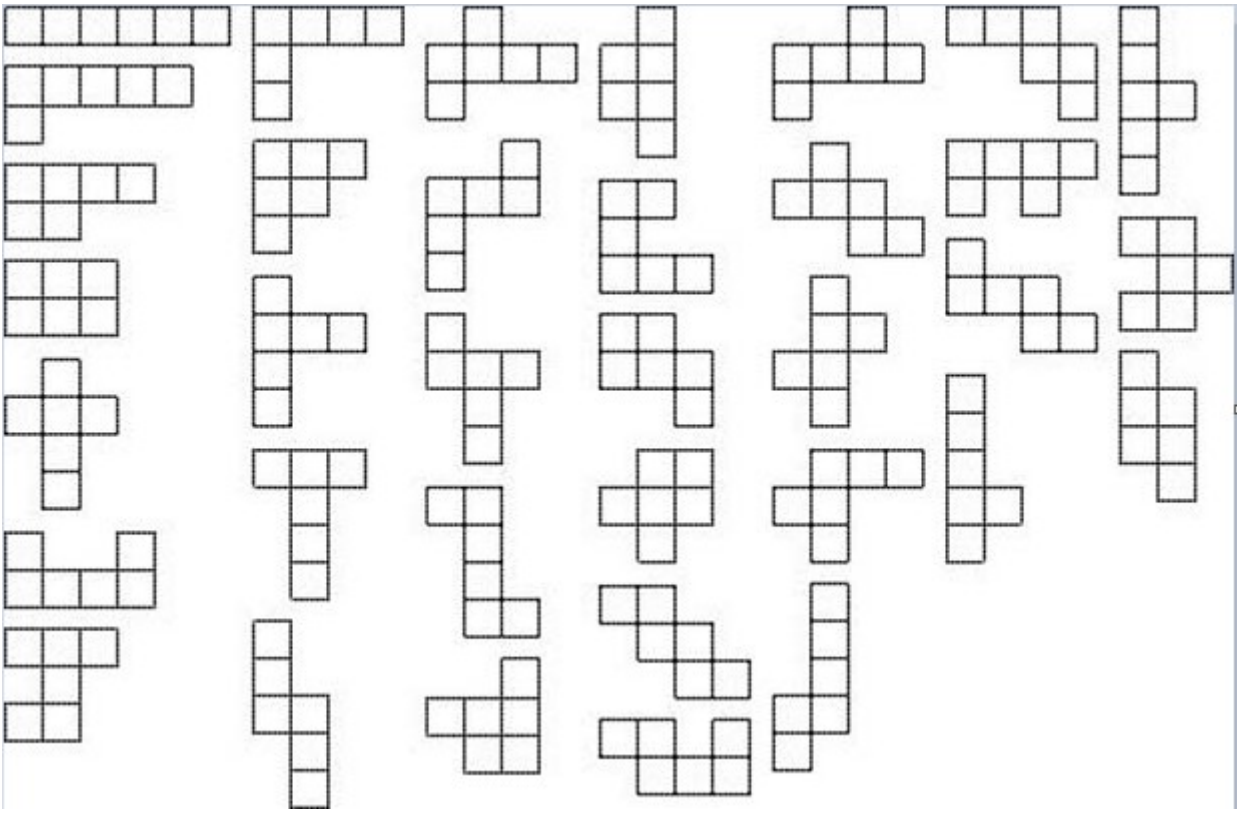

Quais não são planificação do cubo? (Assinala com uma x)